Practice Counting Numbers

Write in the missing numbers.

1	2		4	5
6		8	9	
11	12			
16	17		19	
21		23		25
	27			30

Education.com

Find worksheets, games, lessons & more at education.com/resources

© 2007 - 2019 Education.com